This is a FREE resource from Planpanion.co.uk

Master Recognising 0.001s in Decimal & Fractional Form

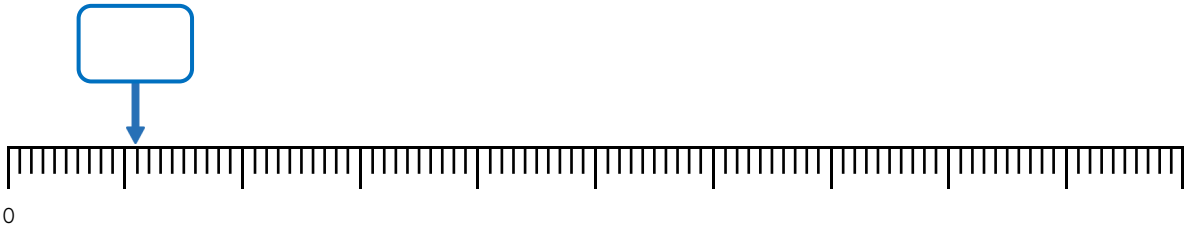

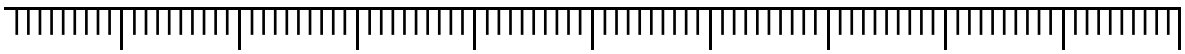

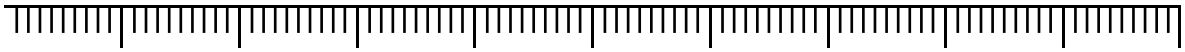

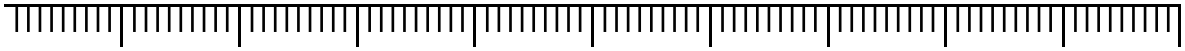

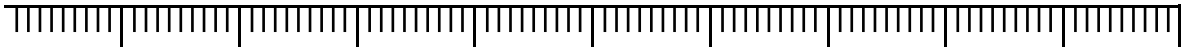

Cut out each section of the number line and stick them all together carefully.

Use the number line to answer fluency questions 1 and 2

Fluency 1 and 2 Number Line

© Planpanion LTD 2024

This is a FREE resource from Planpanion.co.uk

Master Recognising 0.001s in Decimal & Fractional Form

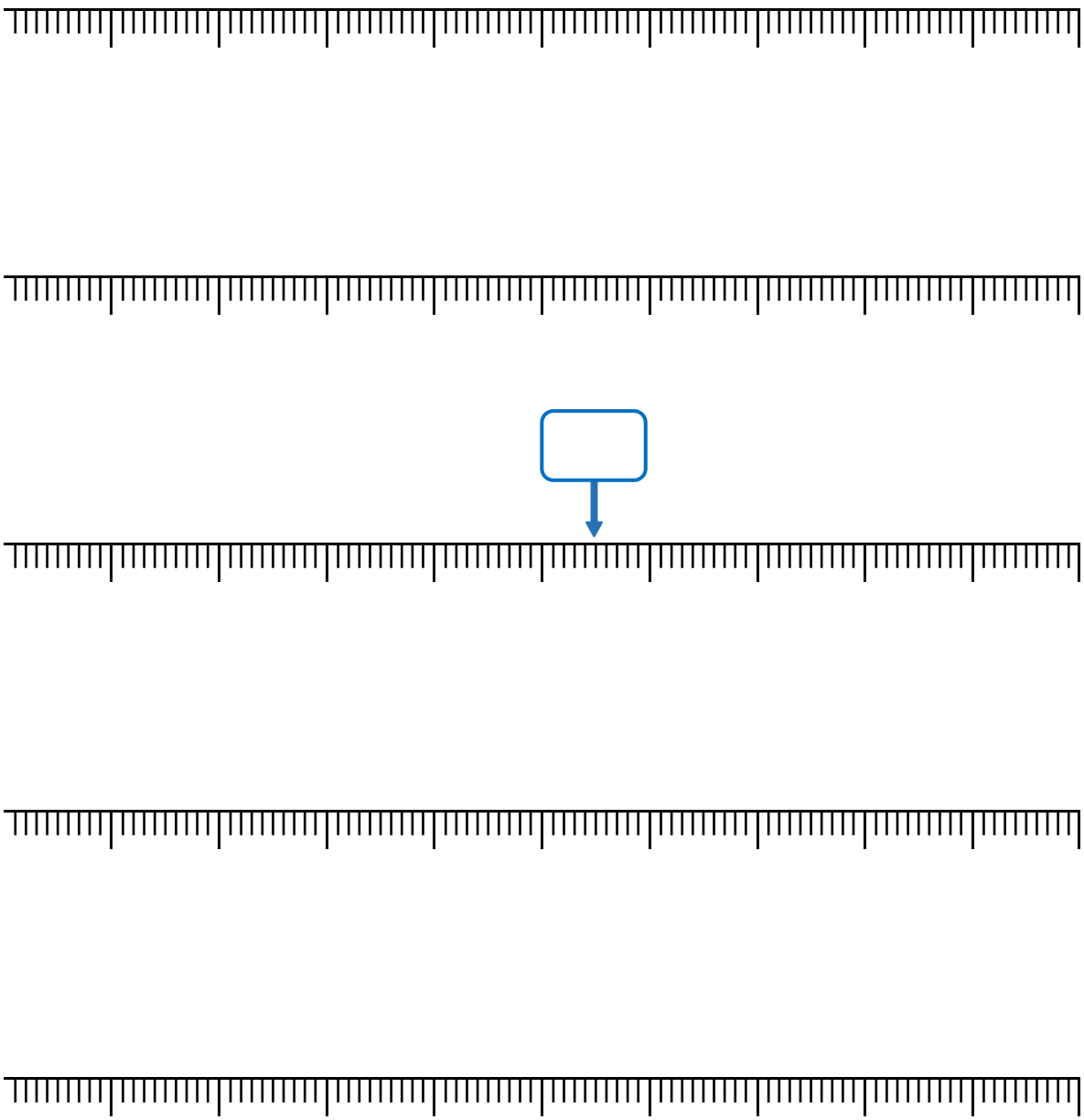

Fluency 1 and 2 Number Line

© Planpanion LTD 2024